MATHNASIUM

Halloween Picture Puzzle

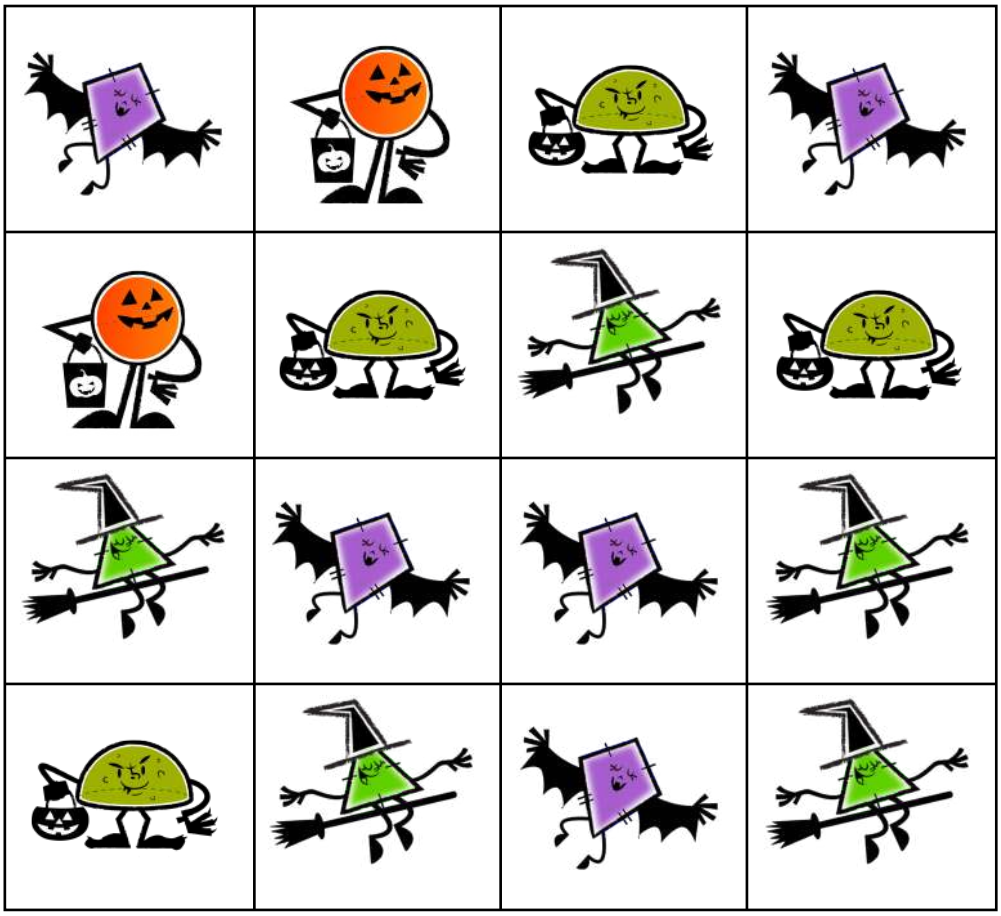

Each Halloween object is worth a different integer value up to (and including) 7.

Use the row totals to work out the value of each object.

=23

=20

=26

=24

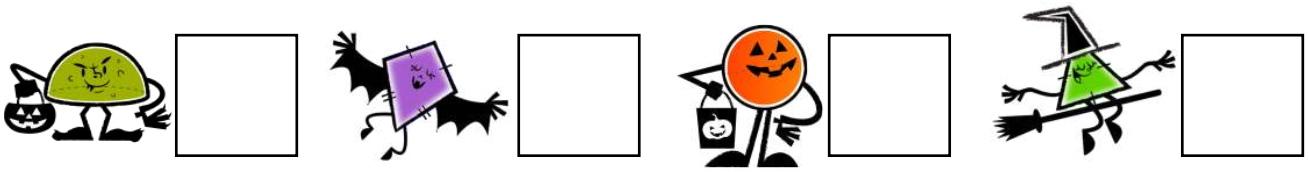

Record the value of each Halloween object below..